Multiply the two numbers using the method in the first question as an example.

47 x 72 =

x	70	2
40	2800	80
7	490	14

```
  2800
    80
   490
+   14
  3384
```

11 x 25 =

x

26 x 88 =

x

39 x 75 =

x

52 x 31 =

x

14 x 28 =

x

15 x 18 =

x

33 x 84 =

x

15 x 45 =

x

19 x 82 =

x
